Name _____ Date _____

Learning Target: I will name fractions on a number line

Session 1: Guided Practice (We Do)

We Do Together: (Teacher Actions)

- Use fraction strips to mark and label fractions on the number line.

1.

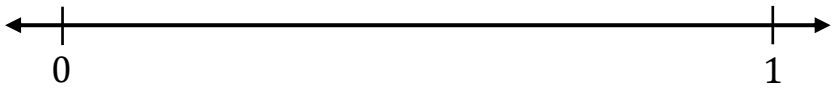

$\frac{4}{6}$

2.

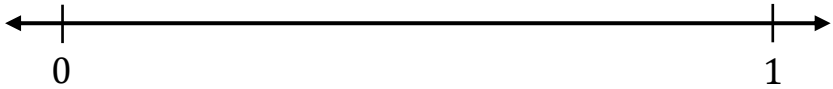

$\frac{3}{4}$

3.

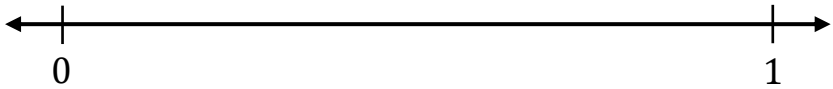

$\frac{3}{8}$

4.

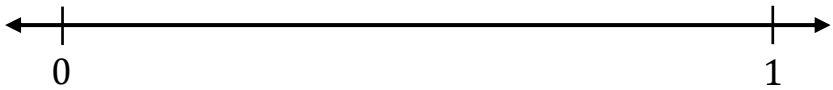

$\frac{1}{3}$

© OAISD, November 2018

Name _____ Date _____

Learning Target: I will name fractions on a number line

Session 1: Guided Practice (We Do - Continued)

You Do Together: (As a class, or in small groups)

- Students take turns leading to mark and label fractions on the number line.

5.

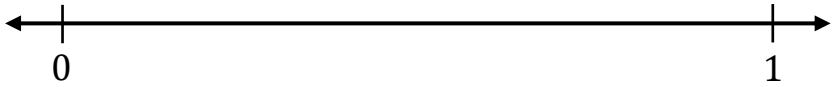

$\frac{5}{8}$

6.

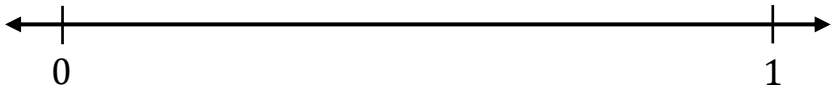

$\frac{1}{4}$

7.

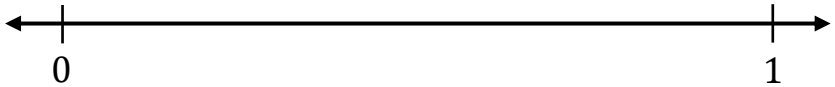

$\frac{5}{6}$

8.

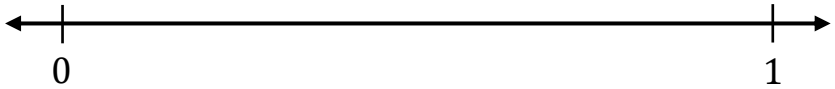

$\frac{7}{8}$

© OAISD, November 2018

Quick Check - Form A

Name_____ Date_____

Learning Target: I will name fractions on a number line.
(Work time: 4 minutes)

Problems 1-2: Write the name of each equal part between 0 and 1.

1.

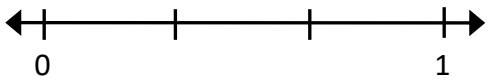

_____

2.

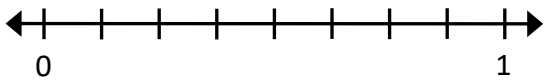

_____

Problems 3-6: Write the name of each fraction.

3.

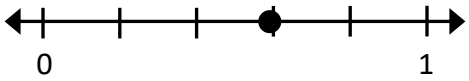

_____

4.

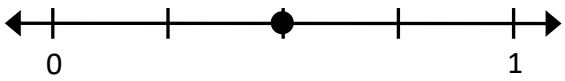

_____

5.

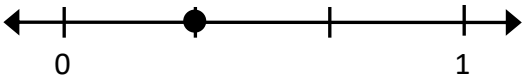

_____

6.

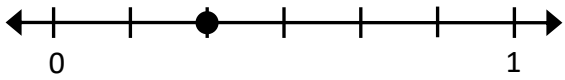

_____

© OAISD, November 2018

Growth Chart

Name_____ Date_____

Learning Target: I will name fractions on a number line.

Goal: 5 out of 6 correct

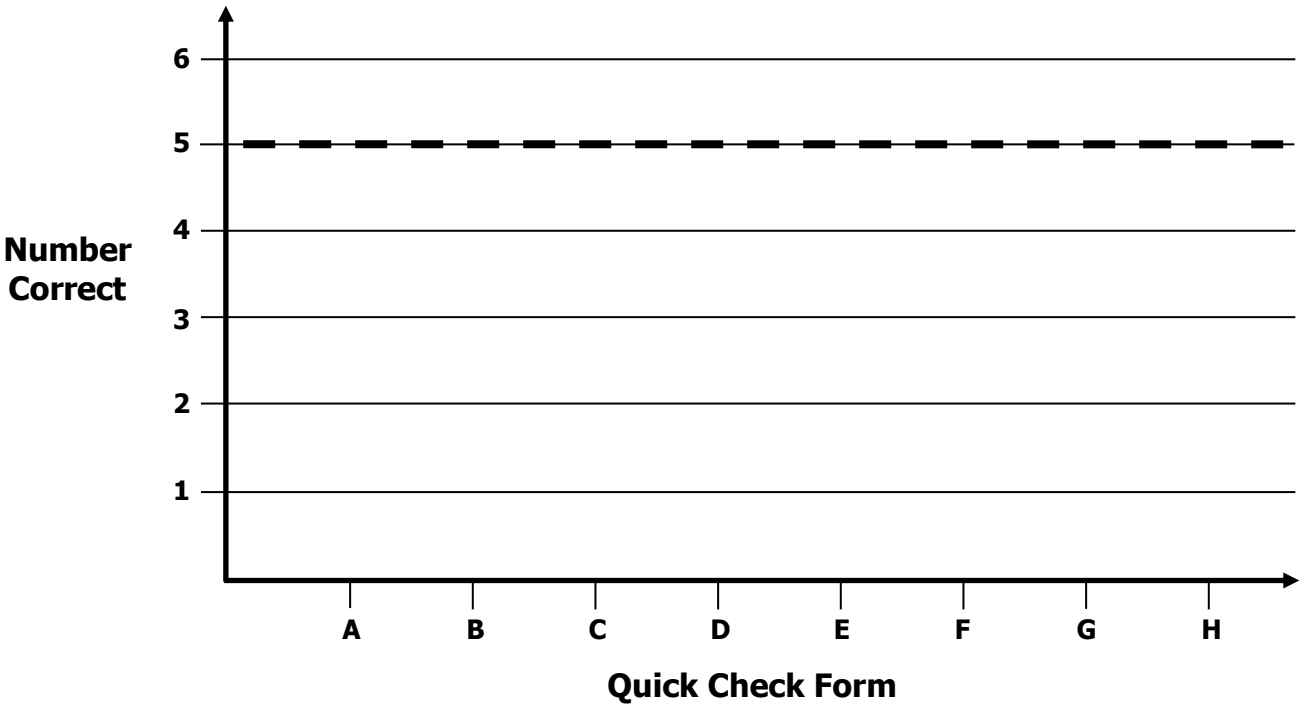

Intervention	Date	Score
Session 1:		
Session 2:		
Session 3:		
Session 4:		
Session 5:		
Session 6:		
Session 7:		
Session 8:		

© OAISD, November 2018

Name _____ Date _____

Learning Target: I will name fractions on a number line

Session 2: Guided Practice (We Do)

We Do Together: (Teacher Actions)

- Use fraction strips to mark and label fractions on the number line.

1.

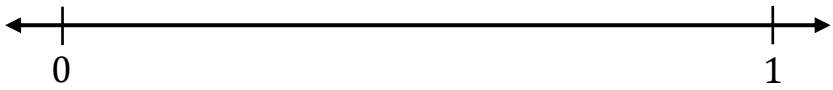

$\frac{5}{6}$

2.

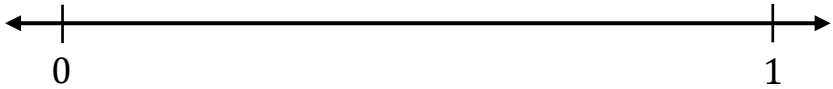

$\frac{1}{4}$

3.

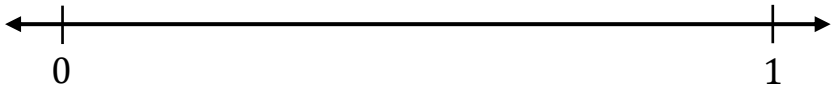

$\frac{5}{8}$

4.

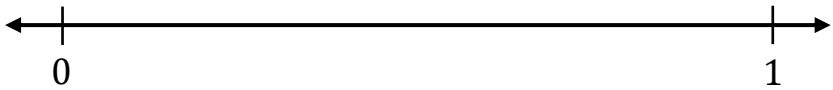

$\frac{2}{3}$

© OAISD, November 2018

Name _____ Date _____

Learning Target: I will name fractions on a number line

Session 2: Guided Practice (We Do - Continued)

You Do Together: (As a class, or in small groups)

- Students take turns leading to mark and label fractions on the number line.

5.

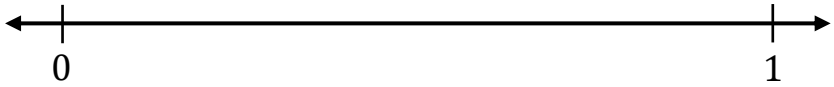

$\frac{3}{8}$

6.

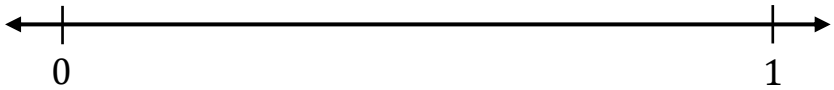

$\frac{2}{4}$

7.

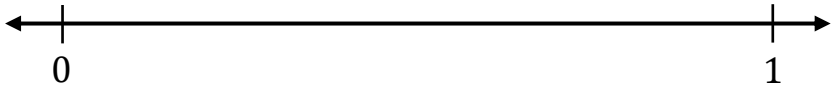

$\frac{4}{6}$

8.

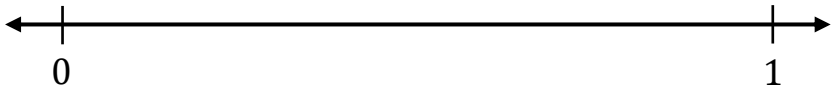

$\frac{1}{3}$

© OAISD, November 2018

Quick Check - Form B

Name_____ Date_____

Learning Target: I will name fractions on a number line.
(Work time: 4 minutes)

Problems 1-2: Write the name of each equal part between 0 and 1.

1.

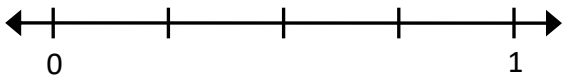

_____

2.

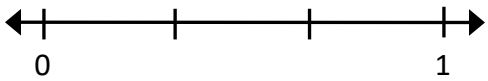

_____

Problems 3-6: Write the name of each fraction.

3.

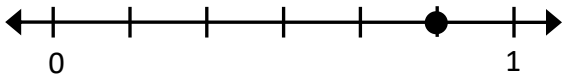

_____

4.

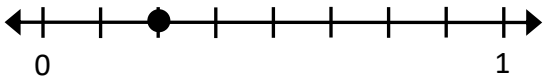

_____

5.

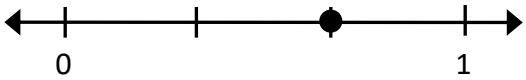

_____

6.

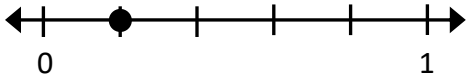

_____

© OAISD, November 2018

Name _____ Date _____

Learning Target: I will name fractions on a number line

Session 3: Guided Practice (We Do)

Materials:

- Fraction strips (1 set per student)

We Do Together: (Teacher Actions)

- Use fraction strips to name the fraction on the number line.

1.

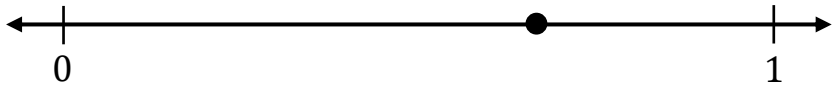

2.

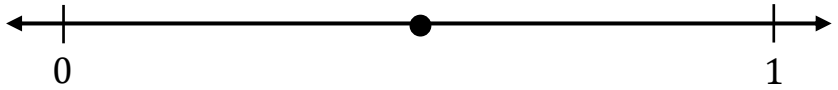

3.

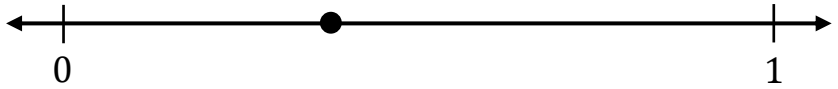

4.

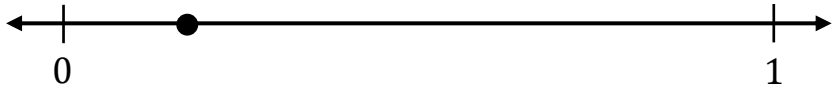

© OAISD, November 2018

Name _____ Date _____

Learning Target: I will name fractions on a number line

Session 3: Guided Practice (We Do - Continued)

You Do Together: (As a class, or in small groups)

- Students take turns leading to name fractions on the number line.

5.

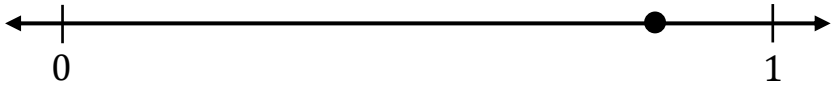

6.

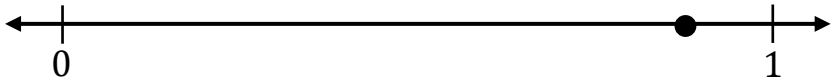

7.

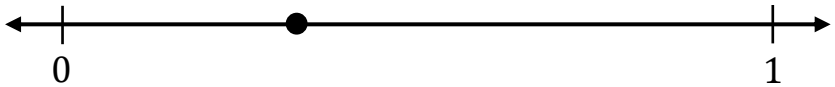

8.

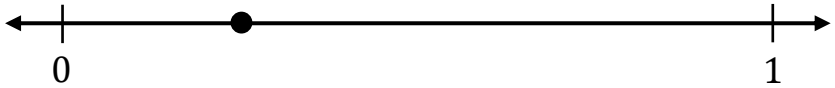

© OAISD, November 2018

Quick Check - Form C

Name_____ Date_____

Learning Target: I will name fractions on a number line.
(Work time: 4 minutes)

Problems 1-2: Write the name of each equal part between 0 and 1.

1.

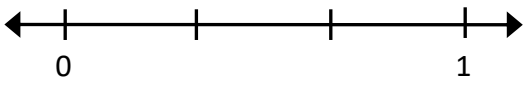

_____

2.

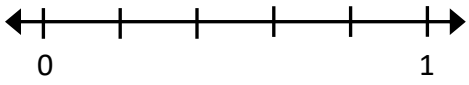

_____

Problems 3-6: Write the name of each fraction.

3.

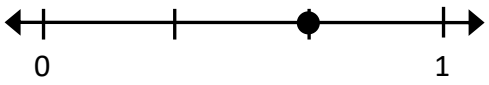

_____

4.

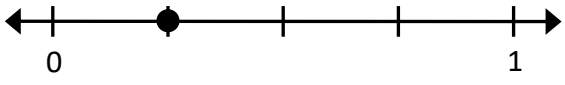

_____

5.

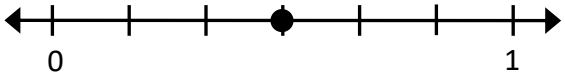

_____

6.

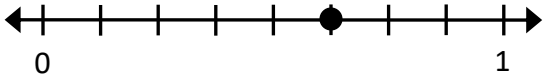

_____

© OAISD, November 2018

Name _____ Date _____

Learning Target: I will name fractions on a number line

Session 4: Guided Practice (We Do)

Materials:

- Fraction strips (1 set per student)

We Do Together: (Teacher Actions)

- Use fraction strips to name the fraction on the number line.

1.

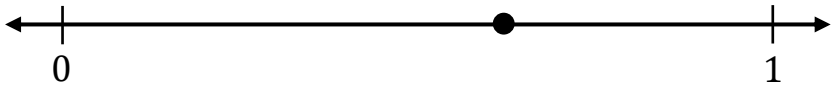

2.

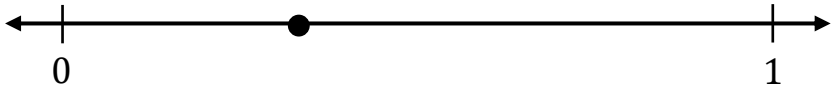

3.

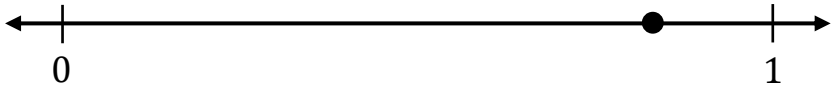

4.

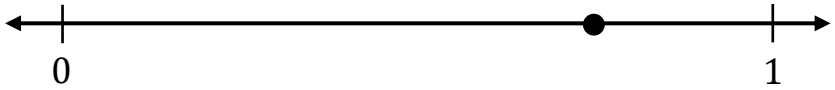

© OAISD, November 2018

Name _____ Date _____

Learning Target: I will name fractions on a number line

Session 4: Guided Practice (We Do - Continued)

You Do Together: (As a class, or in small groups)

- Students take turns leading to name fractions on the number line.

5.

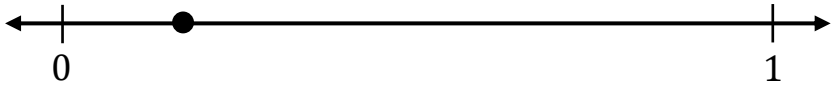

6.

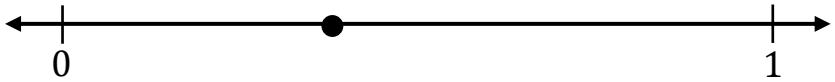

7.

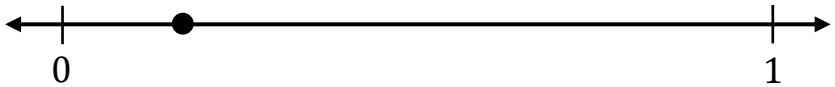

8.

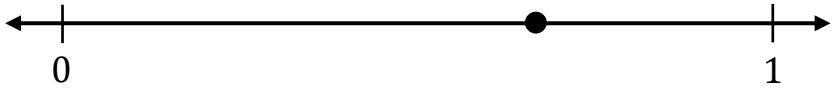

© OAISD, November 2018

Quick Check - Form D

Name_____ Date_____

Learning Target: I will name fractions on a number line.
(Work time: 4 minutes)

Problems 1-2: Write the name of each equal part between 0 and 1.

1.

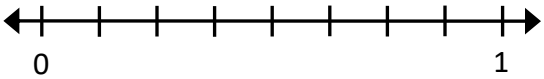

_____

2.

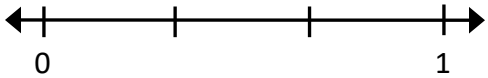

_____

Problems 3-6: Write the name of each fraction.

3.

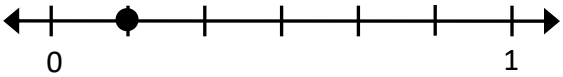

_____

4.

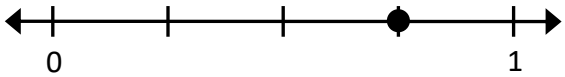

_____

5.

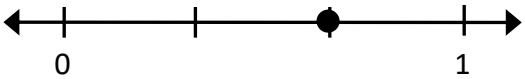

_____

6.

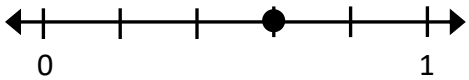

_____

© OAISD, November 2018

Name _____ Date _____

Learning Target: I will name fractions on a number line

Session 5: Guided Practice (We Do)

Materials:

- Fraction strips (1 set per student)

We Do Together: (Teacher Actions)

- Use fraction strips to name the fraction on the number line.

1.

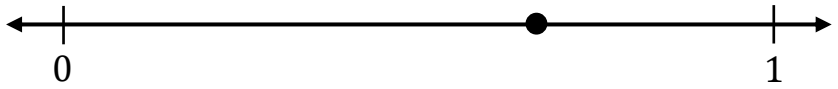

2.

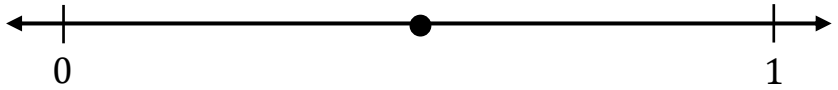

3.

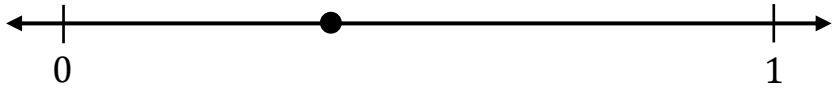

4.

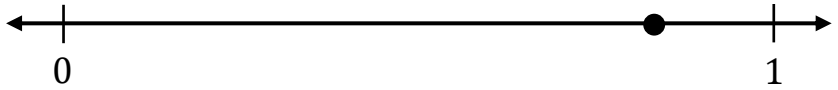

© OAISD, November 2018

Name _____ Date _____

Learning Target: I will name fractions on a number line

Session 5: Guided Practice (We Do - Continued)

You Do Together: (As a class, or in small groups)

- Students take turns leading to name fractions on the number line.

5.

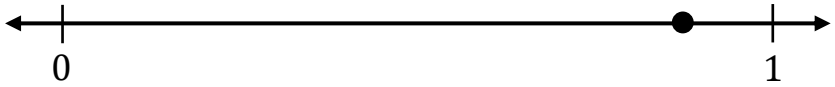

6.

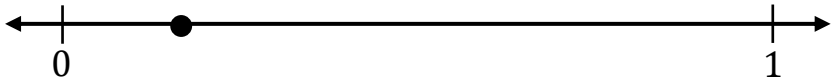

7.

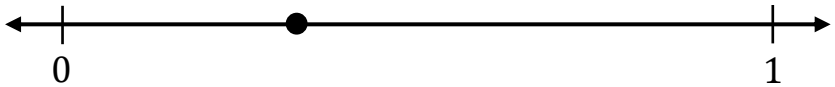

8.

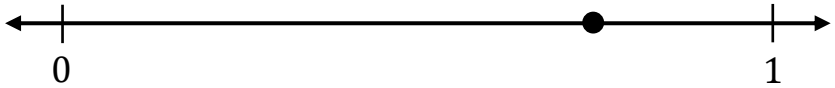

© OAISD, November 2018

Quick Check - Form E

Name_____ Date_____

Learning Target: I will name fractions on a number line.
(Work time: 4 minutes)

Problems 1-2: Write the name of each equal part between 0 and 1.

1.

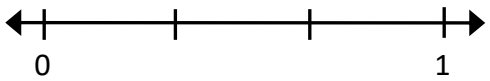

_____

2.

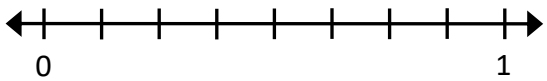

_____

Problems 3-6: Write the name of each fraction.

3.

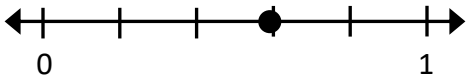

_____

4.

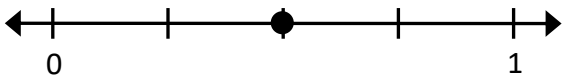

_____

5.

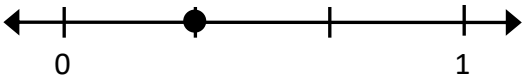

_____

6.

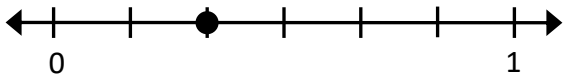

_____

© OAISD, November 2018

Name _____ Date _____

Learning Target: I will name fractions on a number line

Session 6: Guided Practice (We Do)

We Do Together: (Teacher Actions)

- Write the name of each equal part between 0 and 1 on the number line. Then, find the location of the point.

1. 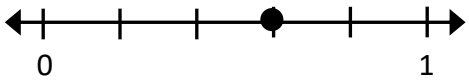 Name of each equal part: _____	**2.** 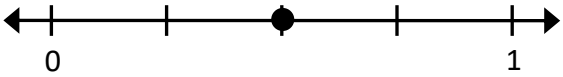 Name of each equal part: _____
3. 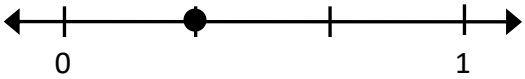 Name of each equal part: _____	**4.** 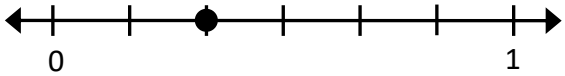 Name of each equal part: _____

© OAISD, November 2018

Name _____ Date _____

Learning Target: I will name fractions on a number line

Session 6: Guided Practice (We Do - Continued)

You Do Together: (As a class, or in small groups)

- Students take turns leading to find the name of each equal part between 0 and 1 and the location of the point.

5. 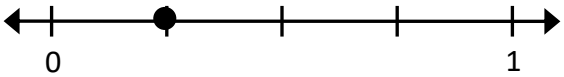 Name of each equal part: _____	**6.** 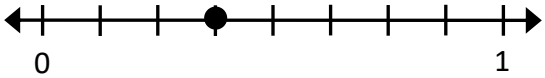 Name of each equal part: _____
7. 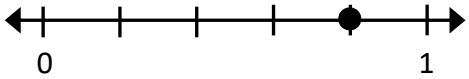 Name of each equal part: _____	**8.** 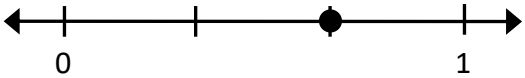 Name of each equal part: _____
9. 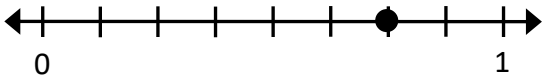 Name of each equal part: _____	**10.** 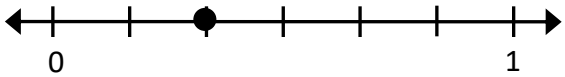 Name of each equal part: _____

© OAISD, November 2018

Quick Check - Form F

Name_____ Date_____

Learning Target: I will name fractions on a number line.
(Work time: 4 minutes)

Problems 1-2: Write the name of each equal part between 0 and 1.

1.

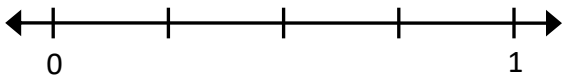

_____

2.

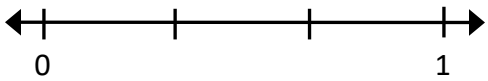

_____

Problems 3-6: Write the name of each fraction.

3.

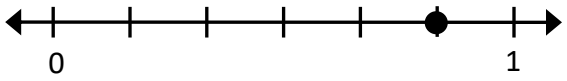

_____

4.

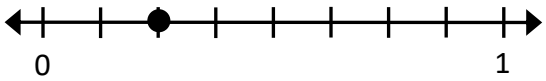

_____

5.

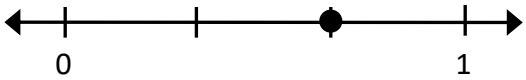

_____

6.

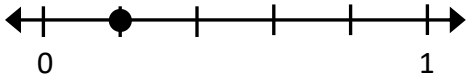

_____

© OAISD, November 2018

Name _____ Date _____

Learning Target: I will name fractions on a number line

Session 7: Guided Practice (We Do)

We Do Together: (Teacher Actions)

- Write the name of each equal part between 0 and 1 on the number line. Then, find the location of the point.

1. 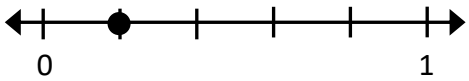 Name of each equal part: _____	**2.** 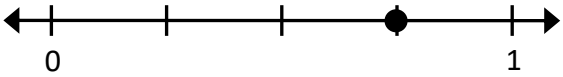 Name of each equal part: _____
3. 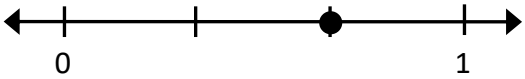 Name of each equal part: _____	**4.** 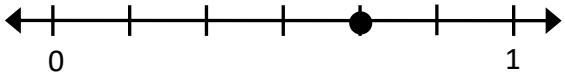 Name of each equal part: _____

© OAISD, November 2018

Name _____ Date _____

Learning Target: I will name fractions on a number line

Session 7: Guided Practice (We Do - Continued)

You Do Together: (As a class, or in small groups)

- Students take turns leading to find the name of each equal part between 0 and 1 and the location of the point.

5. 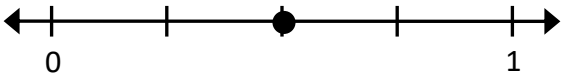 Name of each equal part: _____	**6.** 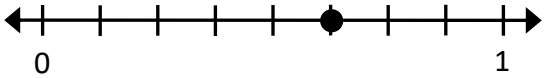 Name of each equal part: _____
7. 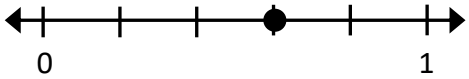 Name of each equal part: _____	**8.** 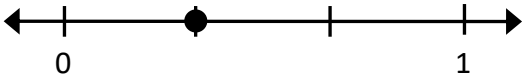 Name of each equal part: _____
9. 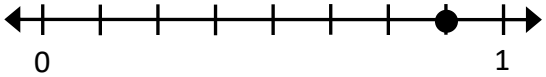 Name of each equal part: _____	**10.** 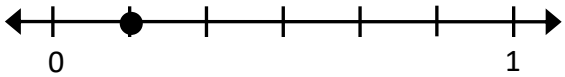 Name of each equal part: _____

© OAISD, November 2018

Quick Check - Form G

Name_____ Date_____

Learning Target: I will name fractions on a number line.
(Work time: 4 minutes)

Problems 1-2: Write the name of each equal part between 0 and 1.

1.

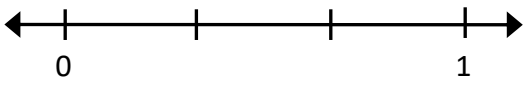

_____

2.

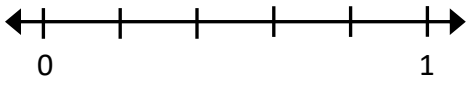

_____

Problems 3-6: Write the name of each fraction.

3.

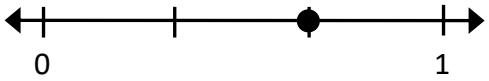

_____

4.

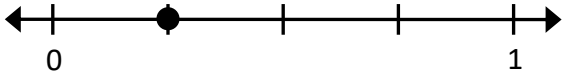

_____

5.

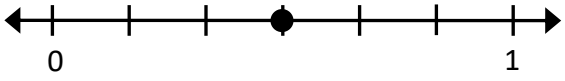

_____

6.

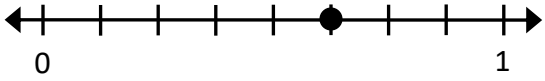

_____

© OAISD, November 2018

Name _____ Date _____

Learning Target: I will name fractions on a number line

Session 8: Guided Practice (We Do)

We Do Together: (Teacher Actions)

- Write the name of each equal part between 0 and 1 on the number line. Then, find the location of the point.

1. 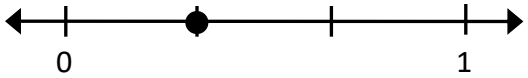 Name of each equal part: _____	**2.** 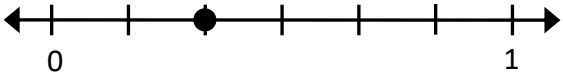 Name of each equal part: _____
3. 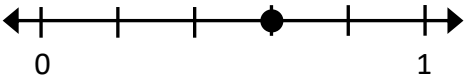 Name of each equal part: _____	**4.** 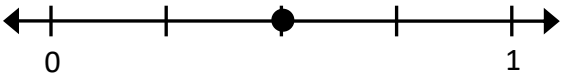 Name of each equal part: _____

© OAISD, November 2018

Name _____ Date _____

Learning Target: I will name fractions on a number line

Session 8: Guided Practice (We Do - Continued)

You Do Together: (As a class, or in small groups)

- Students take turns leading to find the name of each equal part between 0 and 1 and the location of the point.

5. 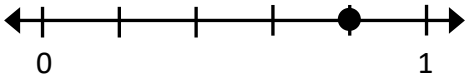 Name of each equal part: _____	**6.** 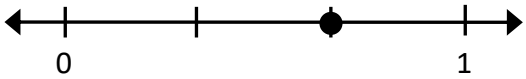 Name of each equal part: _____
7. 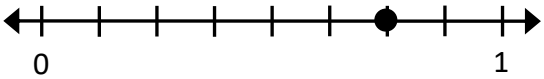 Name of each equal part: _____	**8.** 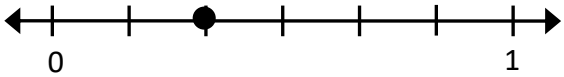 Name of each equal part: _____
9. 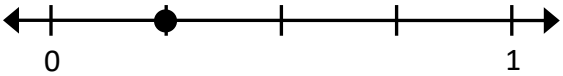 Name of each equal part: _____	**10.** 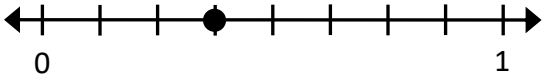 Name of each equal part: _____

© OAISD, November 2018

Quick Check - Form H

Name_____ Date_____

Learning Target: I will name fractions on a number line.
(Work time: 4 minutes)

Problems 1-2: Write the name of each equal part between 0 and 1.

1.

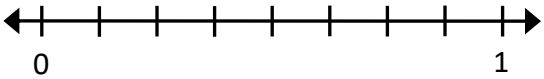

_____

2.

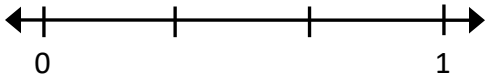

_____

Problems 3-6: Write the name of each fraction.

3.

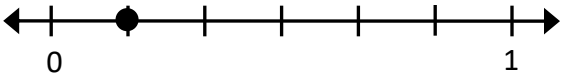

_____

4.

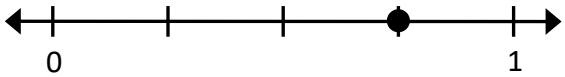

_____

5.

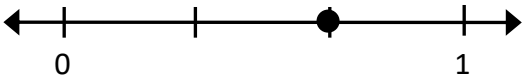

_____

6.

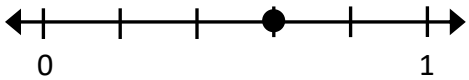

_____

© OAISD, November 2018